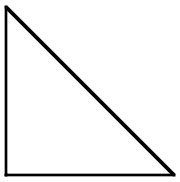

COUNTDOWN Challenge

Composition and Decomposition Using an Isosceles Right Triangle

Make four congruent isoceles right triangles with the model on the left. Then, create the following polygons.

Polygon	# of Sides	Construction
Triangle	3	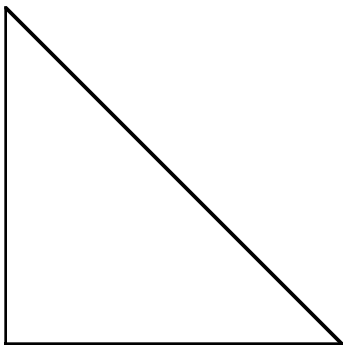
Trapezoid	4	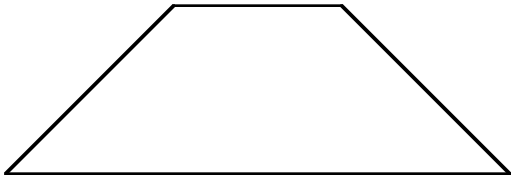
Square	4	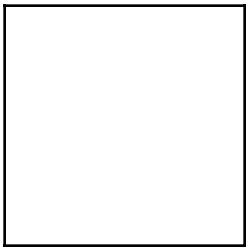
Non-square rectangle	4	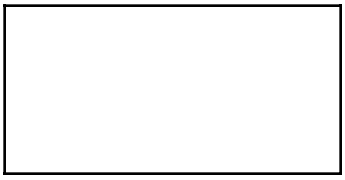
Non-rectangular polygon	?	