COUNTDOWN CHALLENGE

Square Number Patterns

Square numbers and consecutive odd numbers

Number	Square Number Multiplication Form	Whole Form	Exponential Form	Picture Form	Sum of Consecutive Odd Numbers
1	1×1	1	1^2	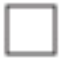	1
2	2×2	4	2^2	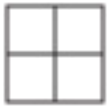	1+3
3			3^2	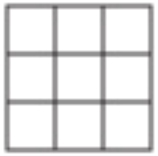	1 + 3 + 5
4					1 + 3 + 5 + 7
5					
6					