MathFLIX CHALLENGE

The Infinite Pine Tree

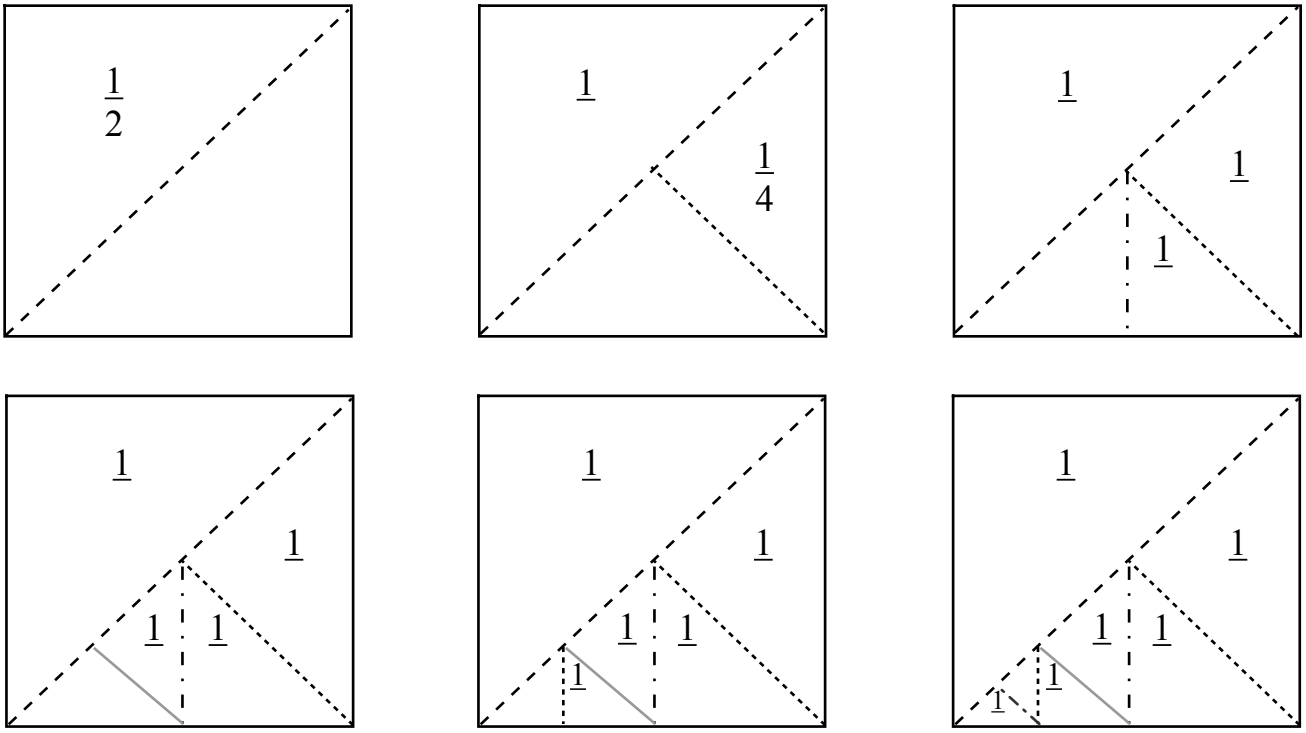

Fill in the denominator for the unit fractions in each of the squares below.

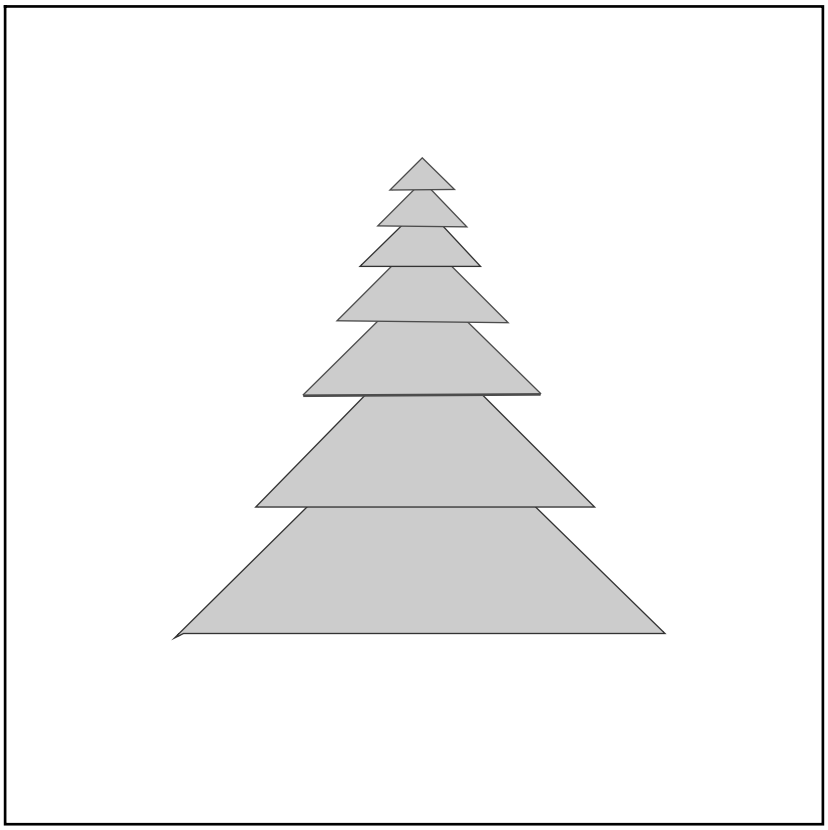

Cut out the square below to create your own infinite pine tree that looks like the one pictured. Complete the table.

# of cuts	size of section	size of remainder
0	1	0
1	1/2	1/2
2		1/4
3		
4		
5		